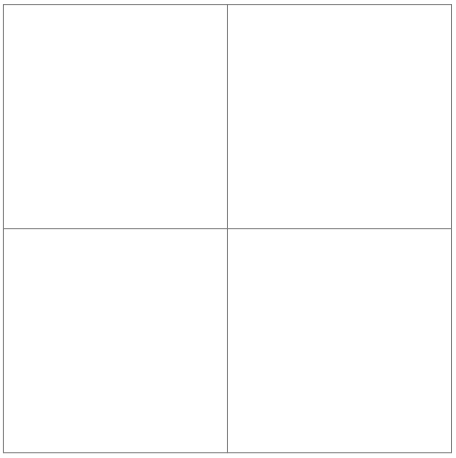

A''

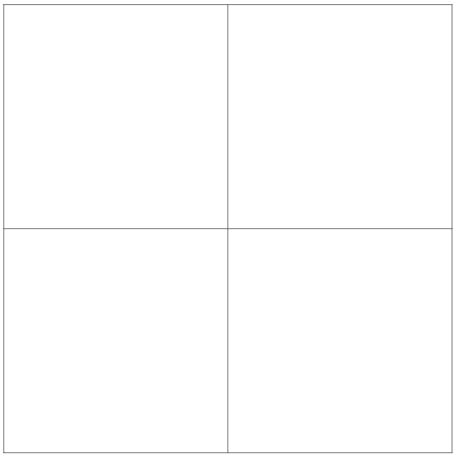

A'''

Man bestimme in allen Rissen, welchen Weg das von den vier markierten Punkten abfließende Wasser nimmt.

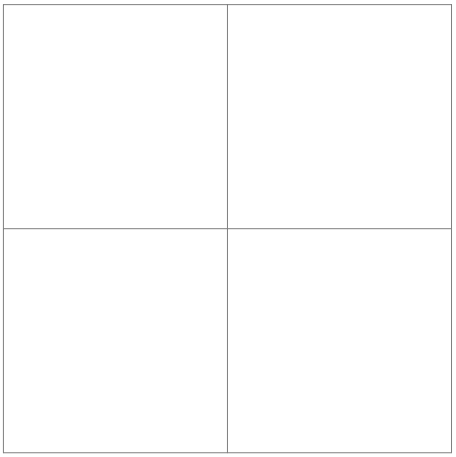

A'

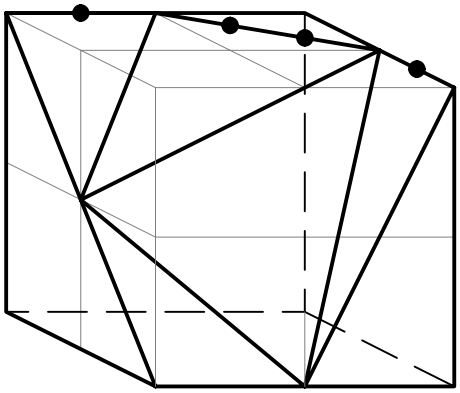

A

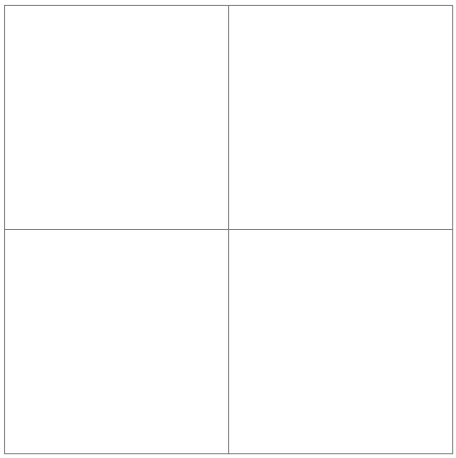

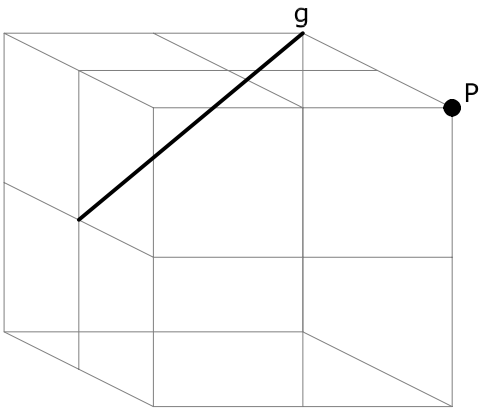


Man bestimme den Abstand des Punktes P von der Geraden g.

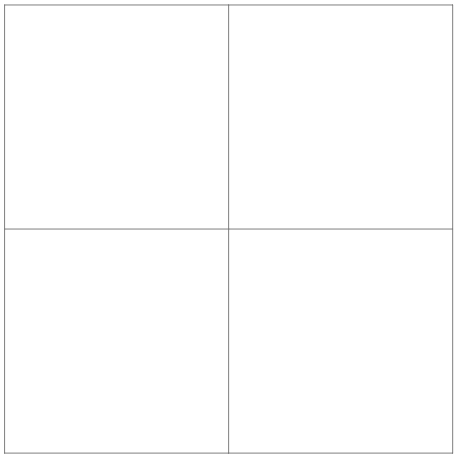

Matrikelnummer: Name: