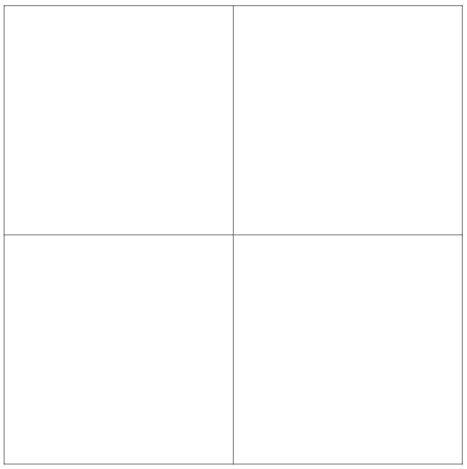

A''

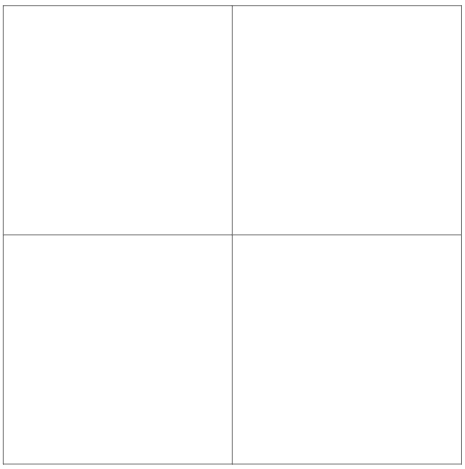

A'''

Man bestimme in allen Rissen, welchen Weg das von den drei markierten Punkten abfließende Wasser nimmt.

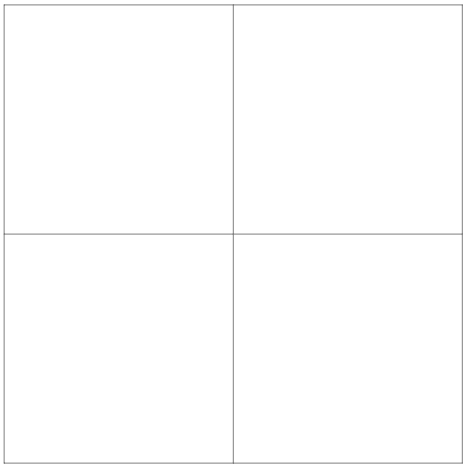

A'

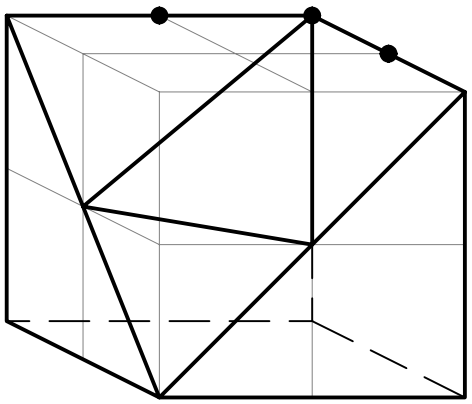

A

P''

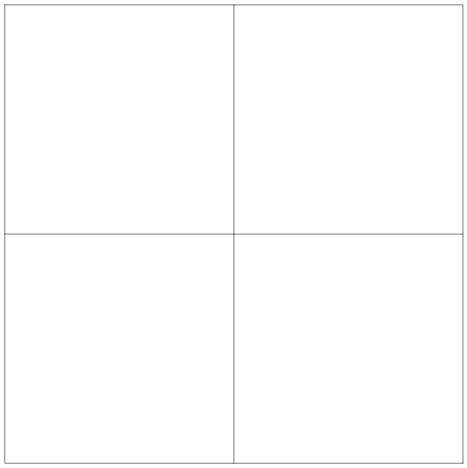

Man bestimme den Abstand des Punktes P von der Ebene ε.

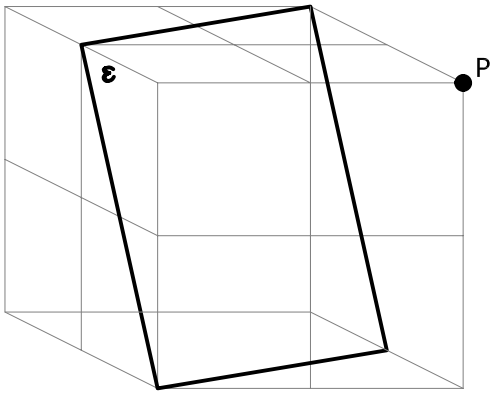

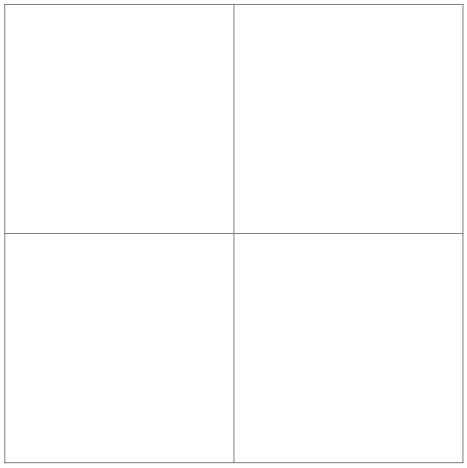

P'

Matrikelnummer: Name: